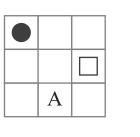
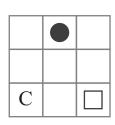
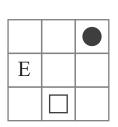


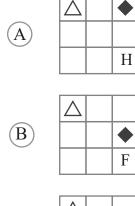
puzzle 1


Which option gives the correct answer?

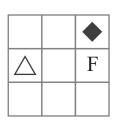




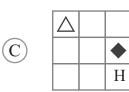













puzzle 2

puzzle 4

What is the missing number in the following pattern?



puzzle 3

Which number is needed to complete the puzzle?

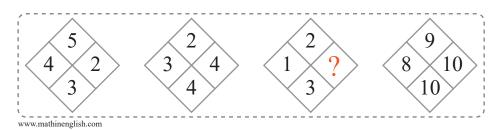
7	9
2	3

21	27
6	9

35	45
10	?

www.mathinenglish.com

Which number completes the puzzle here?





Answer to brain teasers

puzzle 1 : C

All symbols move 1 step clockwise around the center. The letters follow a +2 pattern.

puzzle 2: 2

The digits in the 2nd row multiply to 64, those in the 3rd to 72.

puzzle 3: 15 The numbers in the square follow a ratio of 1:3:5.

puzzle 4: 4

The numbers in the same position in the first 3 squares add up to the numbers in the 4th square.