puzzle 1

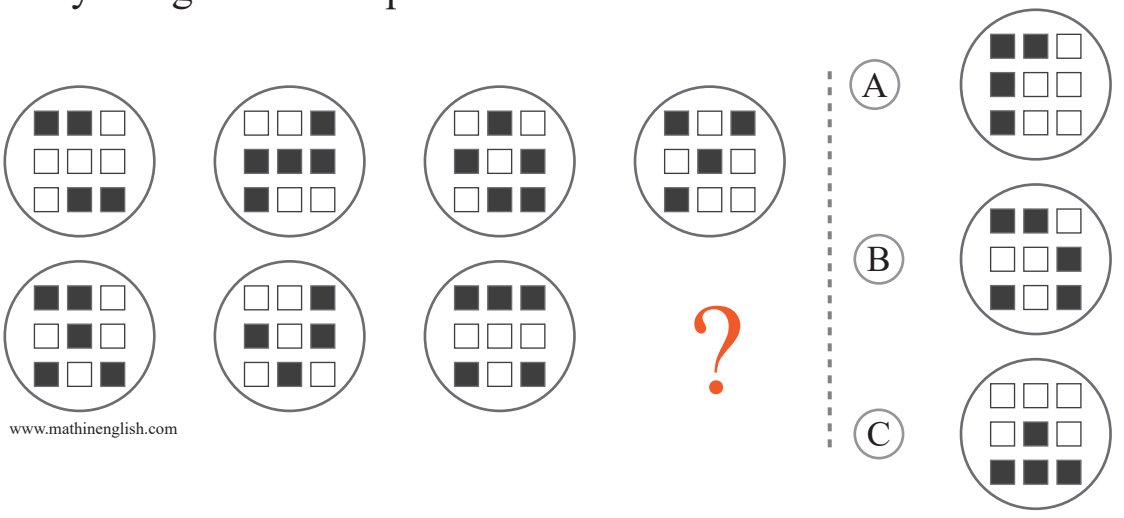

Can you figure out the pattern here ?

puzzle 2

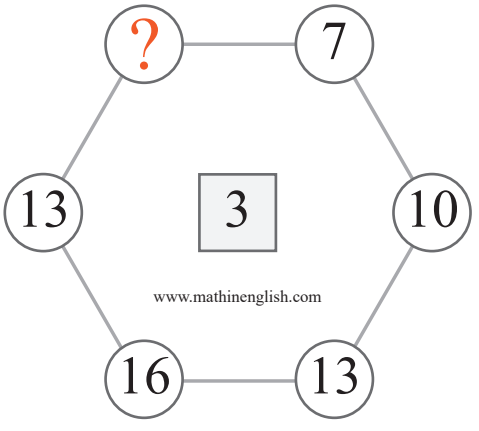

Which number is missing here?

puzzle 3

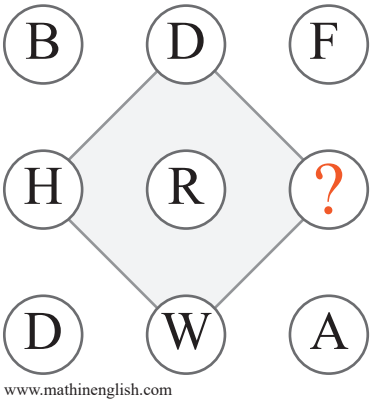

Which letter is missing here ?

puzzle 4

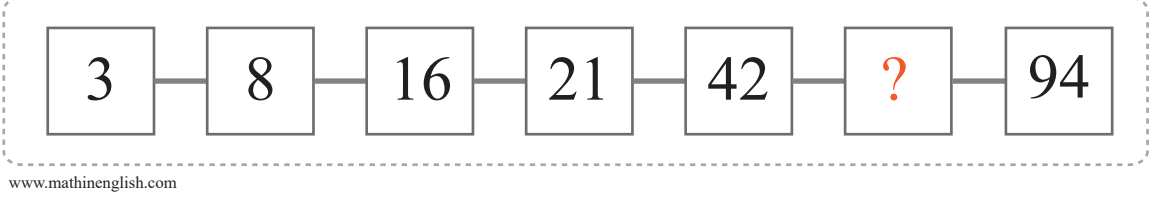

What number completes the sequence ?

copyright: www.mathinenglish.com

Answer to brain teasers

puzzle 1 : C
When added together, each horizontal pair of 2 shapes is completely shaded.

puzzle 2 : 10
The difference between 2 adjacent numbers in the hexagon ring is always 3.

puzzle 3 : Z
The 3rd cell in each row is the sum of the values of the first 2.

puzzle 4 : 47
First step is + 5, second step is ×2, third + 5, 4th ×2, and so on.

copyright: www.mathinenglish.com