puzzle 1

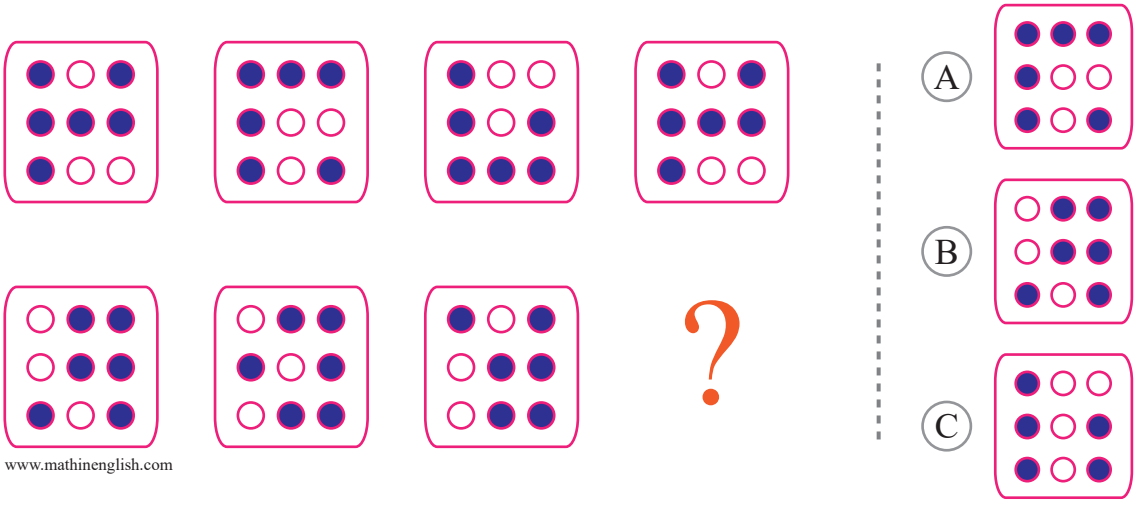

Which option would come next in this pattern ?

www.mathinenglish.com

puzzle 2

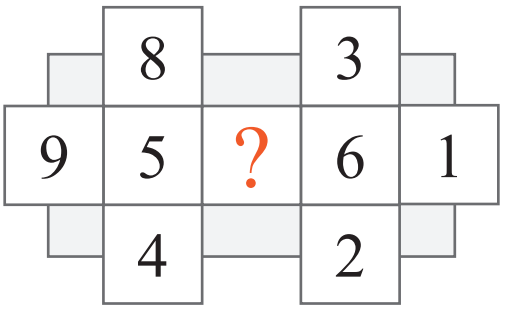

What is the missing number in the following pattern ?

www.mathinenglish.com

puzzle 3

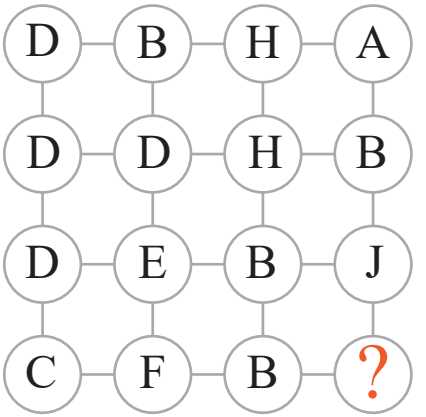

Which letter is needed to complete the puzzle ?

www.mathinenglish.com

puzzle 4

Which number replaces the question mark ?

3	4
2	1

8	4
2	3

8	6
8	?

6	9
4	5

www.mathinenglish.com

copyright: www.mathinenglish.com

Answer to brain teasers

puzzle 1 : B
The dots in a square move 2 steps in vertical direction in the next square in the rows.

puzzle 2 : 7
7 is missing in the 1 to 9 range.

puzzle 3 : I
The product of the first 2 cells is equal to the product of the 3rd and 4th cell in each row.

puzzle 4 : 4
Multiply the top 2 digits in a square to get the bottom 2 digits reversed.

copyright: www.mathinenglish.com