puzzle 1

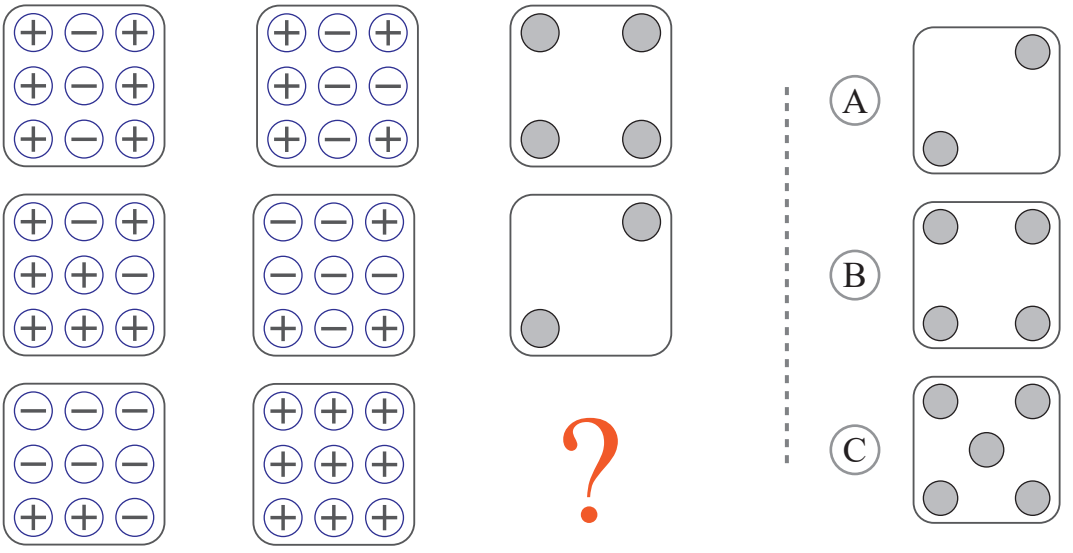

Can you figure out the pattern here ?

www.mathinenglish.com

puzzle 2

What is the missing number in this puzzle ?

9	8	?
2	6	1
2	0	5
5	2	3

www.mathinenglish.com

puzzle 3

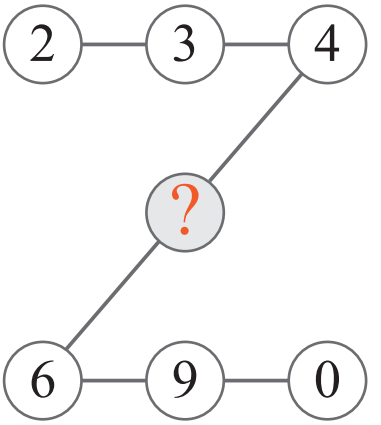

Which number completes the pattern ?

www.mathinenglish.com

puzzle 4

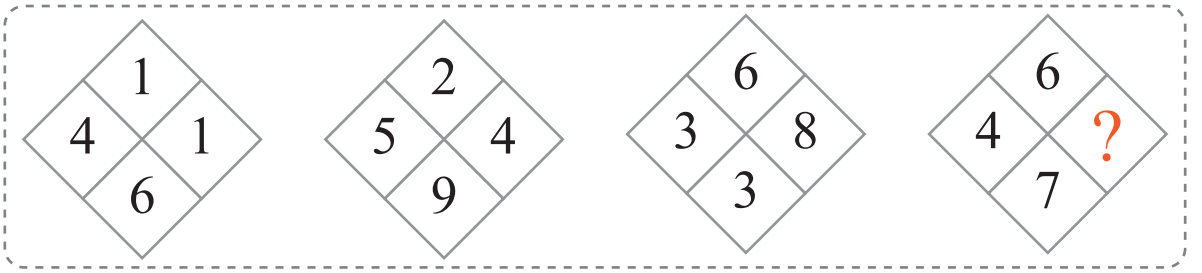

Which number completes this number sequence ?

www.mathinenglish.com

copyright: www.mathinenglish.com

Answer to brain teasers

puzzle 1 : C
In each row, count the number of positive cells and subtract the negative cells. The 3rd cell gives the difference.

puzzle 2 : 9
For each column, the top digit is equal to the sum of the other 3.

puzzle 3 : 5
Basic addition: 234 + 456 equals 690

puzzle 4 : 2
The difference between the vertical and horizontal 2 digit number is 25 in each diamond .

copyright: www.mathinenglish.com