puzzle 1

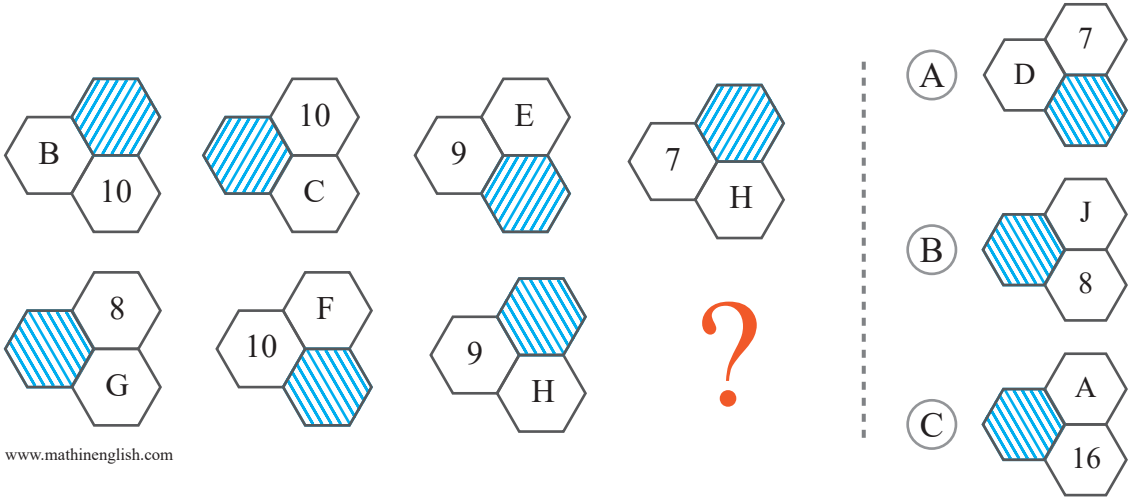

Which option completes this pattern ?

www.mathinenglish.com

puzzle 2

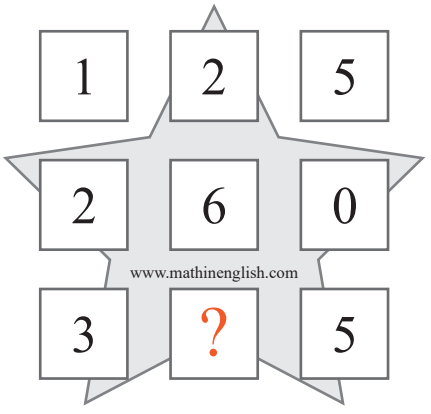

What is the missing number here?

www.mathinenglish.com

puzzle 3

Which number completes the pattern ?

6	7	9
2	1	1
4	6	8
?	5	7

www.mathinenglish.com

puzzle 4

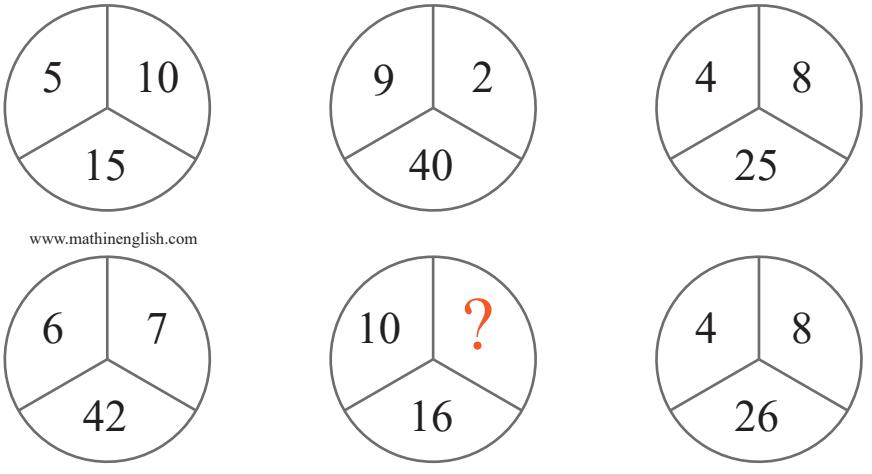

Which number completes the sequence ?

www.mathinenglish.com

copyright: www.mathinenglish.com

Answer to brain teasers

puzzle 1 : B
The shaded part and symbols in each shape move 2 places clockwise.
The sum of the letter and number increase by 1 in both rows.

puzzle 2 : 8
Bottom row minus the middle row equal the top row.

puzzle 3 : 2
Top row is the sum of the 2nd and 3rd row, bottom row the difference.

puzzle 4 : 15
In each row, the 3rd circle shows the difference between the numbers in the 1st and 2nd circle.

copyright: www.mathinenglish.com