puzzle 1

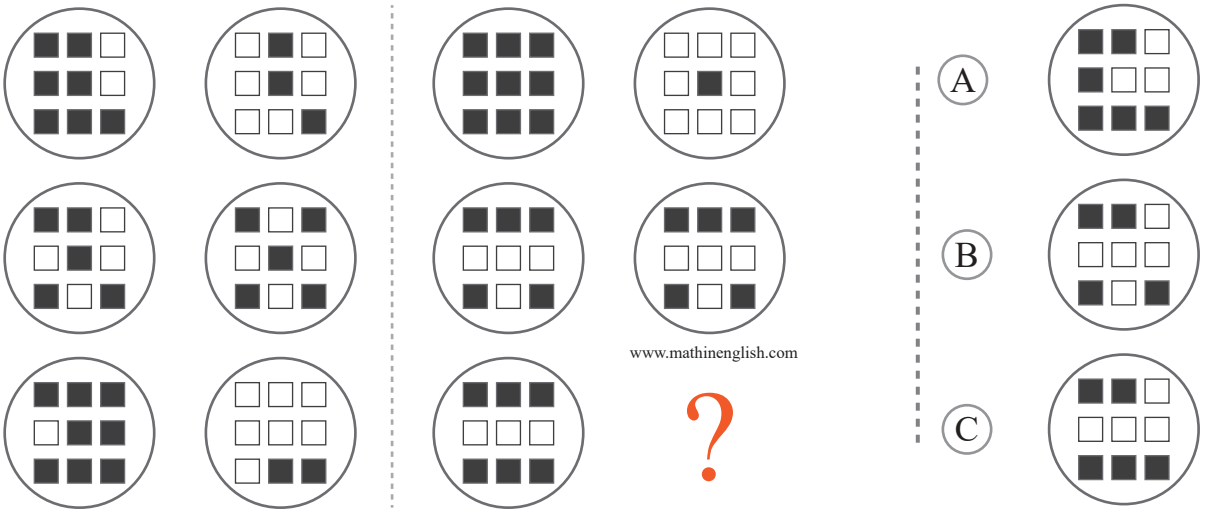

What is the correct option in this pattern ?

puzzle 2

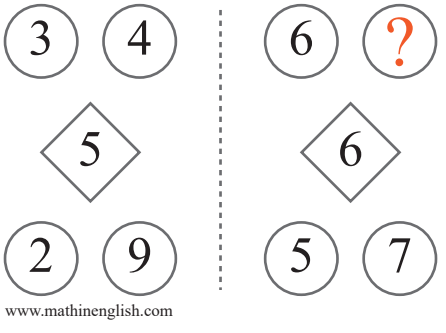

Which number is missing here?

puzzle 3

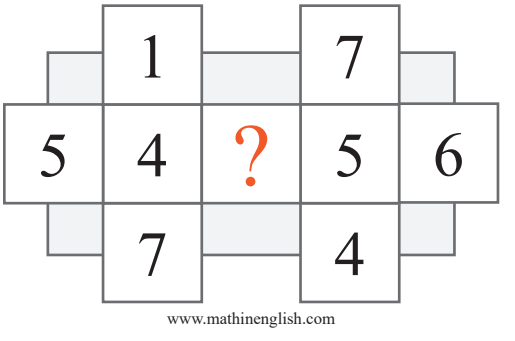

Which number is missing in this brain teaser?

puzzle 4

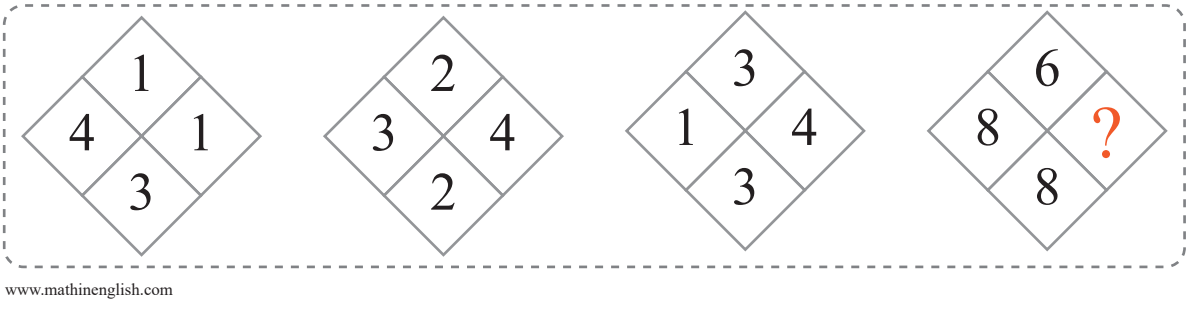

Which number replaces the question mark ?

copyright: www.mathinenglish.com

Answer to brain teasers

puzzle 1 : B
Each horizontal pair of circles is made up of 10 shaded squares altogether.

puzzle 2 : 3
63 minus 6 equals 57.

puzzle 3 : 3
The average of 1, 5, 7 and 3 is 4, and the average of 7, 6 , 4 and 3 is 5.

puzzle 4 : 9
The cells in the first 3 diamonds add up to the value of the 4th in the same position.

copyright: www.mathinenglish.com