## puzzle 1

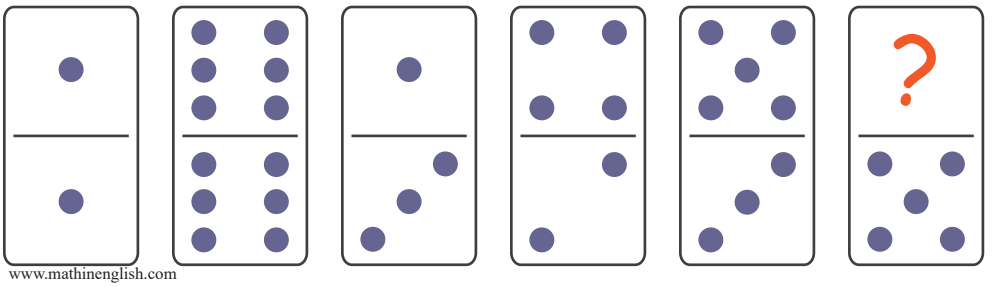

What top number completes this domino pattern ?

## puzzle 2

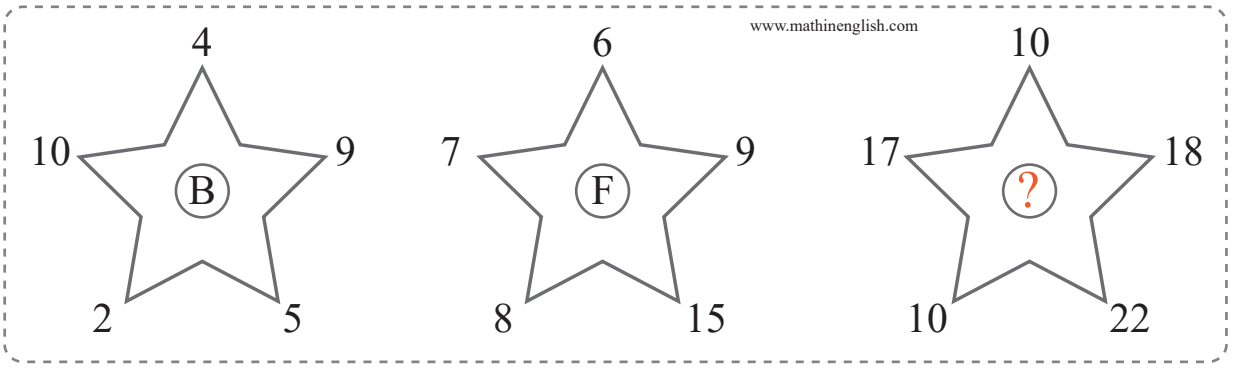

Which letter is missing ?

## puzzle 3

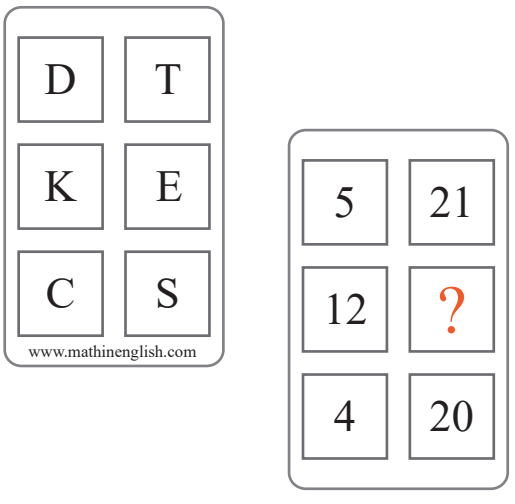

What is the missing number ?

## puzzle 4

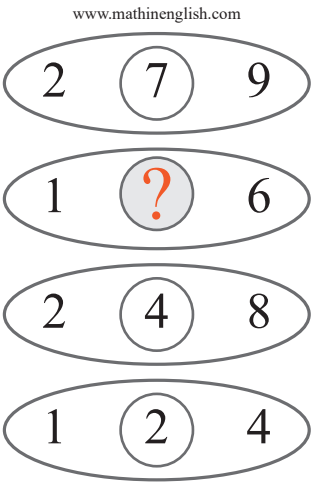

What is the value of the question mark ?

copyright: www.mathinenglish.com

# Answer to brain teasers

**puzzle 1** : 5
The dominoes show all the even numbers that can be made.

**puzzle 2** : H
The letter and numbers in the 3rd star are the sum of those in the 1st and 2nd.

**puzzle 3** : 6
Add 1 to the numbers to get the letter values in the 1st block.

**puzzle 4** : 8
Divide the number formed by the 1st 2 digits by 3 to get the 3rd.

copyright: www.mathinenglish.com