puzzle 1

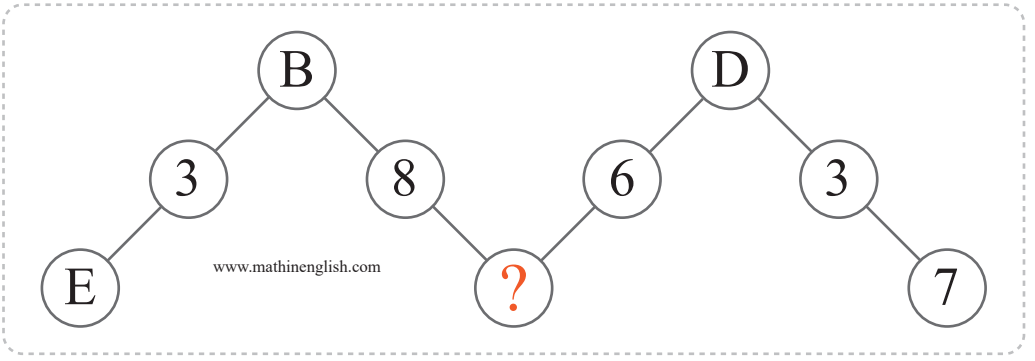

Which letter is missing here ?

puzzle 2

Which number is missing in this puzzle?

3	4
6	5

www.mathinenglish.com

16	12
10	14

8	5
14	?

6	2
10	14

puzzle 3

What is the missing number in this brain teaser ?

www.mathinenglish.com

2	5	0
1	2	5

3	?	6
1	5	8

puzzle 4

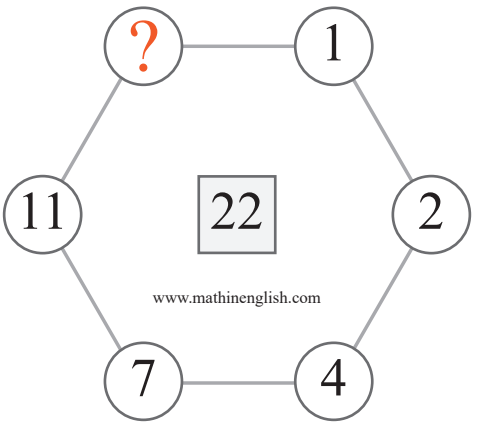

What is the missing number in this pattern ?

copyright: www.mathinenglish.com

Answer to brain teasers

puzzle 1 : J
Take the difference between the top and bottom to get the middle number. E - B = 3.

puzzle 2 : 11
The 4 numbers in the 1st square follow a + 1 pattern. + 2 in the 2nd, and so on.

puzzle 3 : 1
The 2 top numbers are double the value of the 2 bottom numbers.

puzzle 4 : 16
Starting with the numbers follow a +1, +2, +3, +4, +5, +6 pattern.

copyright: www.mathinenglish.com