9 by 9 Bridges

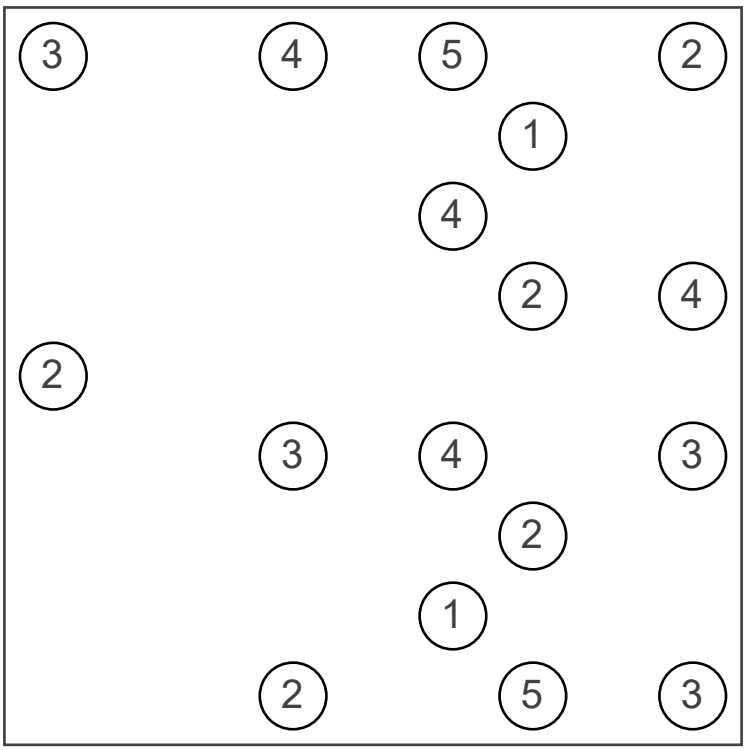

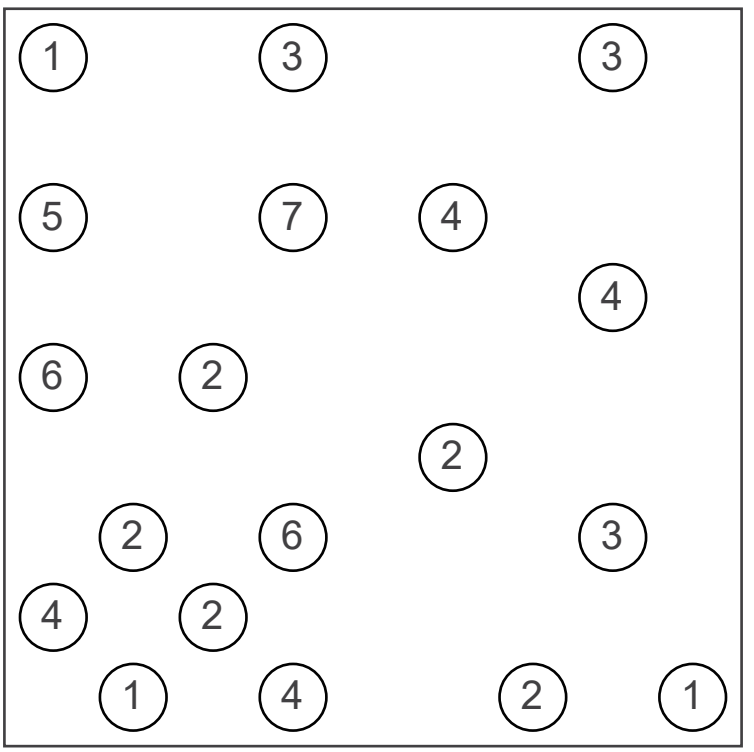

Connect all numbered circles (islands) by drawing horizontal or vertical lines (bridges) between them.The number of bridges that connects an island must be equal to the number of that island. The maximum number of bridges between two islands is 2 and bridges may not cross each other.

copyright: www.mathinenglish.com

Answers

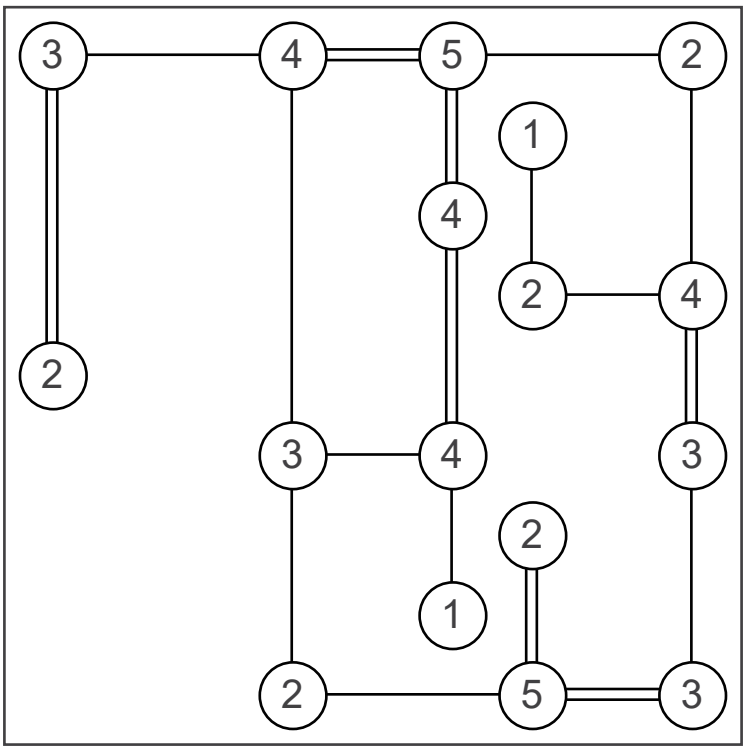

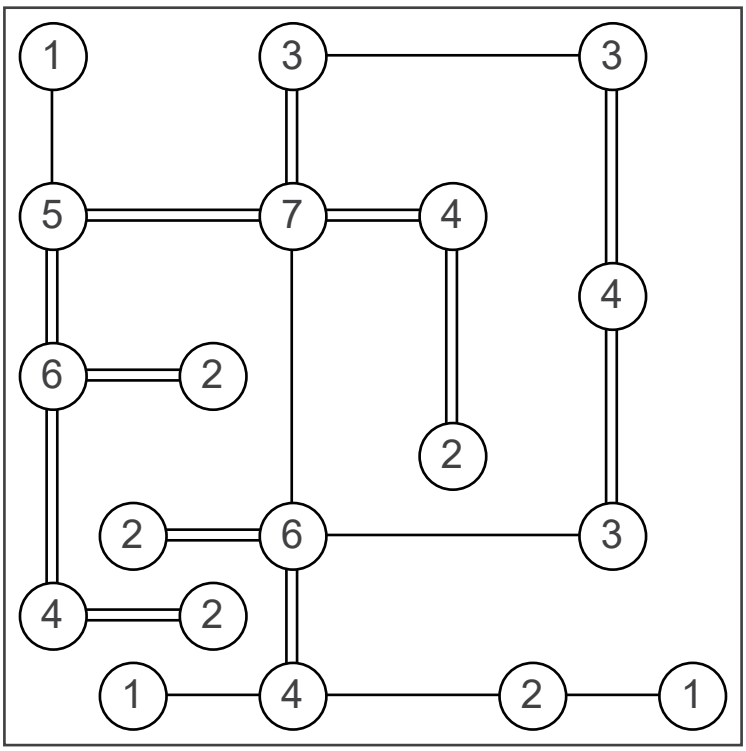

Connect all numbered circles (islands) by drawing horizontal or vertical lines (bridges) between them.The number of bridges that connects an island must be equal to the number of that island. The maximum number of bridges between two islands is 2 and bridges may not cross each other.

copyright: www.mathinenglish.com