## 25 Product and Sum!

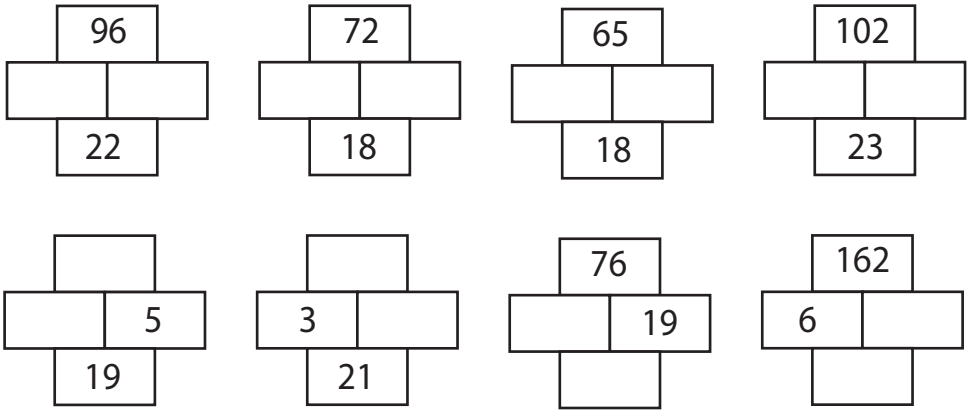

Fill in the missing numbers. The top numbers are the products and the bottom numbers are the sums of the 2 numbers in the middle blocks.

## 26 Shape equations!

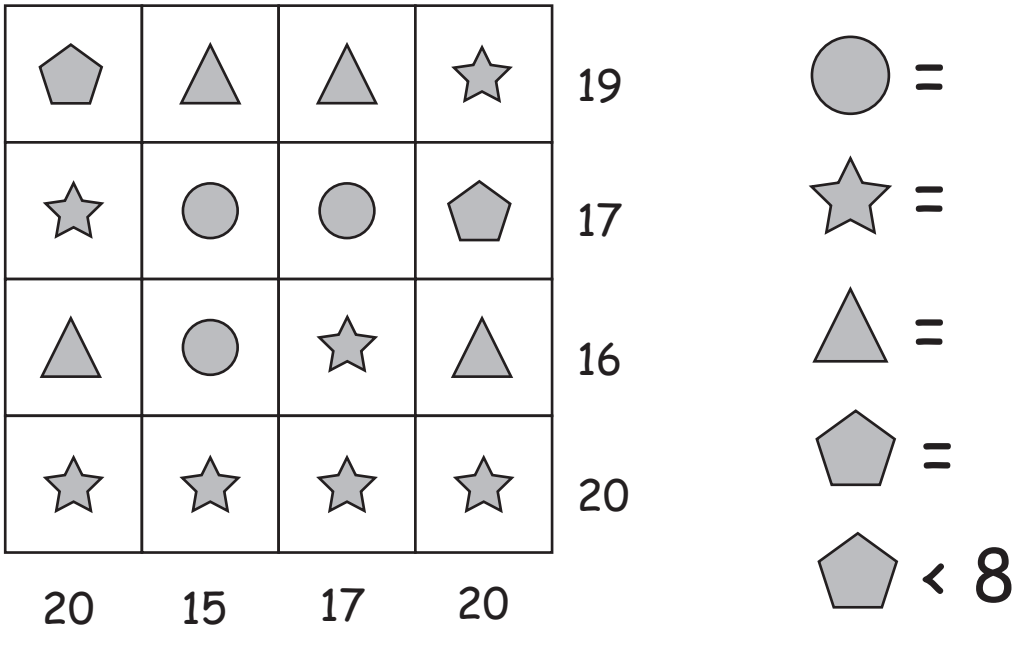

The sum of the symbols of each row the square are given. Can you find the value of each shape?

trial and error!

Copyright www.mathinenglish.com

## 25 Product and Sum!

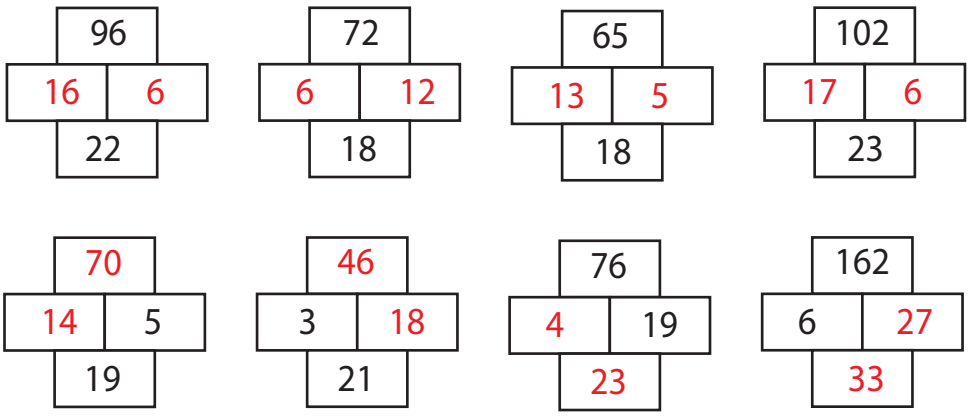

Fill in the missing numbers. The top numbers are the products and the bottom numbers are the sums of the 2 numbers in the middle blocks.

## 26 Shape equations!

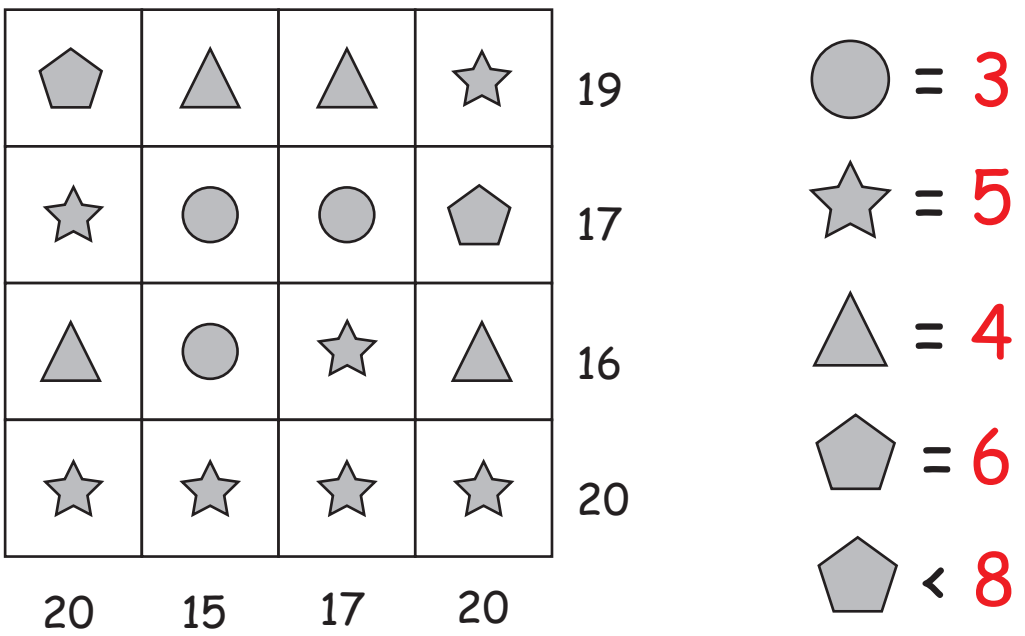

The sum of the symbols of each row the square are given.
Can you find the value of each shape?

trial and error!

Copyright www.mathinenglish.com