True or false

Are the following statements true (T) or false (F) ?

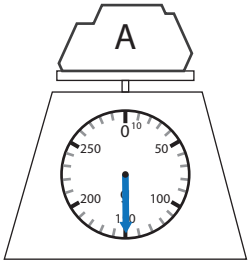

The weight of A is 150 grams. T

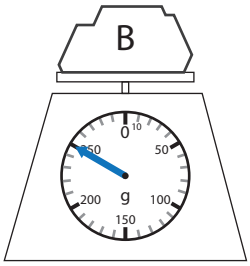

B weighs more than 300 grams. ☐

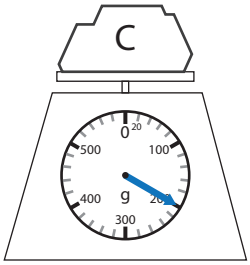

C weighs between 100 and 300 grams. ☐

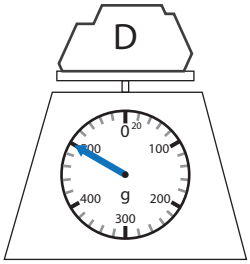

The weight of D is 600 grams. ☐

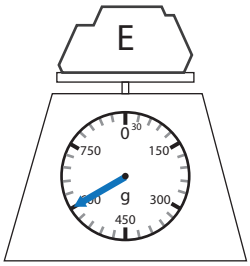

The weight of E is 600 grams. ☐

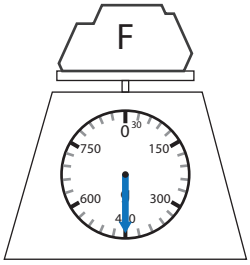

F weighs more than 500 grams. ☐

True or false

Are the following statements true (T) or false (F) ?

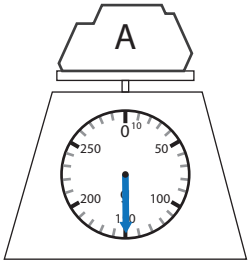

The weight of A is 150 grams. T

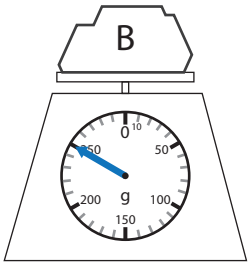

B weighs more than 300 grams. F

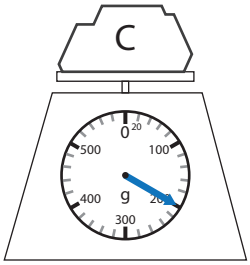

C weighs between 100 and 300 grams. T

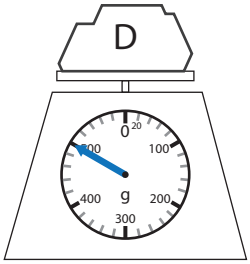

The weight of D is 600 grams. F

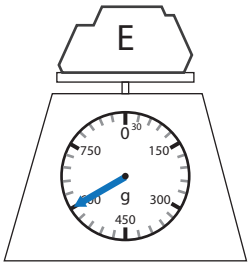

The weight of E is 600 grams. T

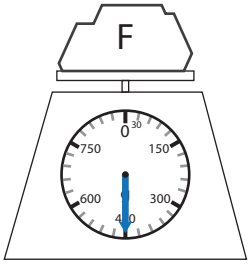

F weighs more than 500 grams. F