Drawing hands to the nearest 15 minutes

Draw the hands on the clock

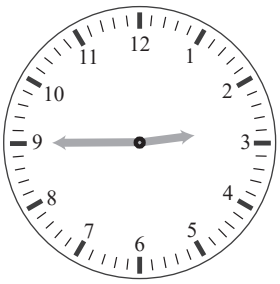

quarter to 3

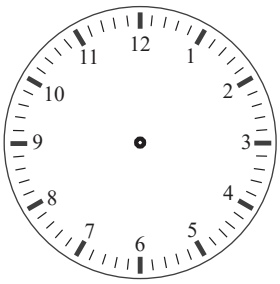

quarter past 4

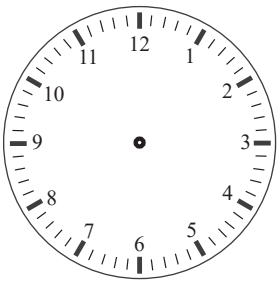

quarter to 4

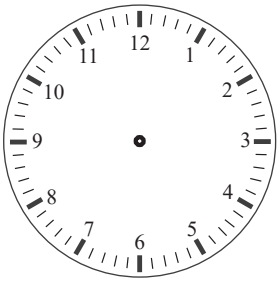

quarter past 5

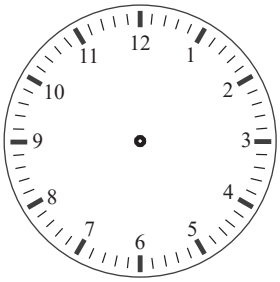

quarter to 6

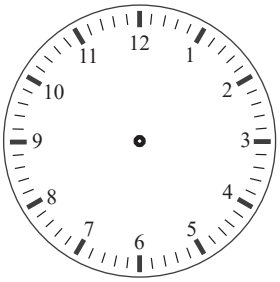

quarter past 7

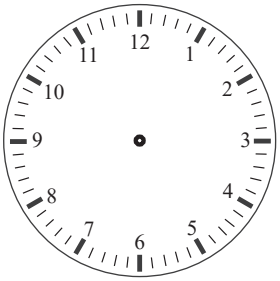

quarter to 8

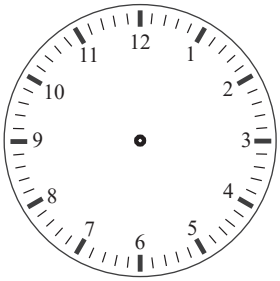

quarter past 8

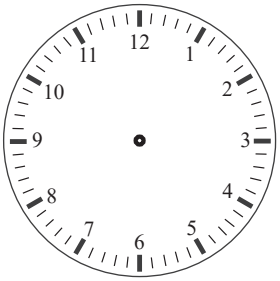

quarter to 9

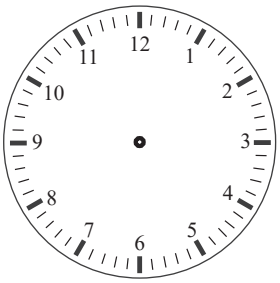

quarter past 10

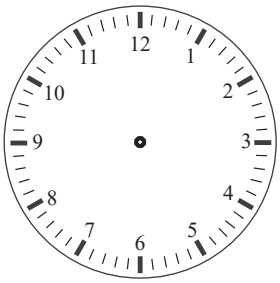

quarter to 11

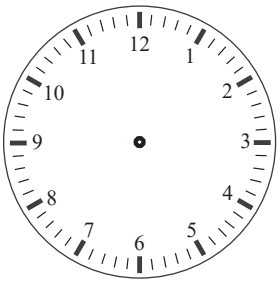

quarter past 11

Drawing hands to the nearest 15 minutes

Draw the hands on the clock

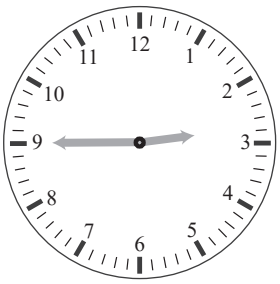

quarter to 3

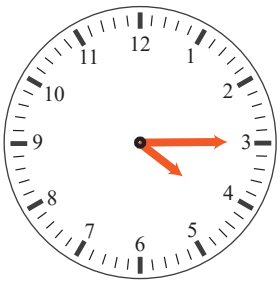

quarter past 4

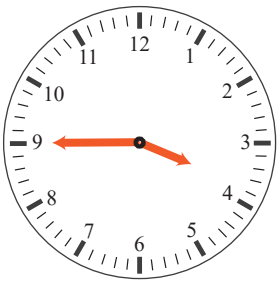

quarter to 4

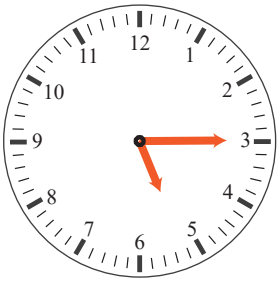

quarter past 5

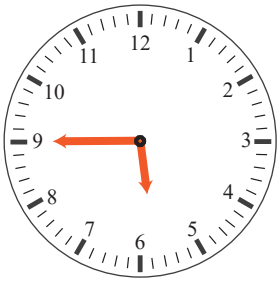

quarter to 6

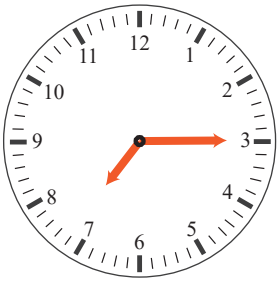

quarter past 7

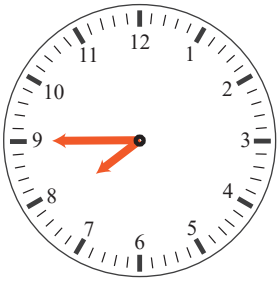

quarter to 8

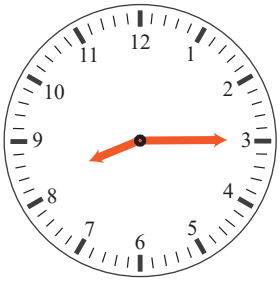

quarter past 8

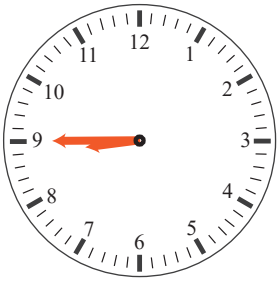

quarter to 9

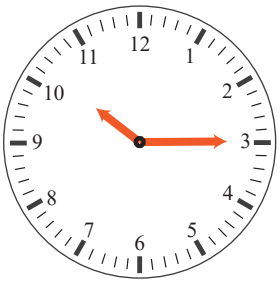

quarter past 10

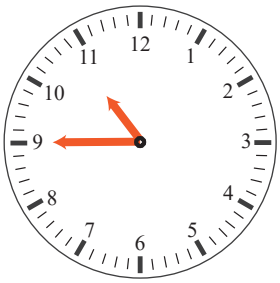

quarter to 11

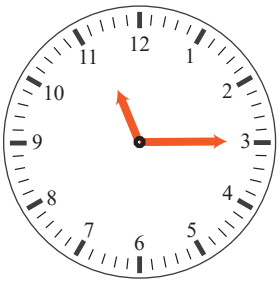

quarter past 11